SAYI ÇALIŞMASI

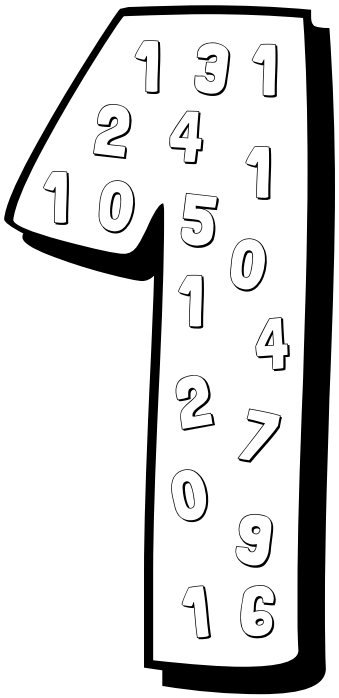

1 Sayısının içerisindeki 1 rakamlarını bulup daire içine alalım. Sayıları tamamlayalım.

1

1

1

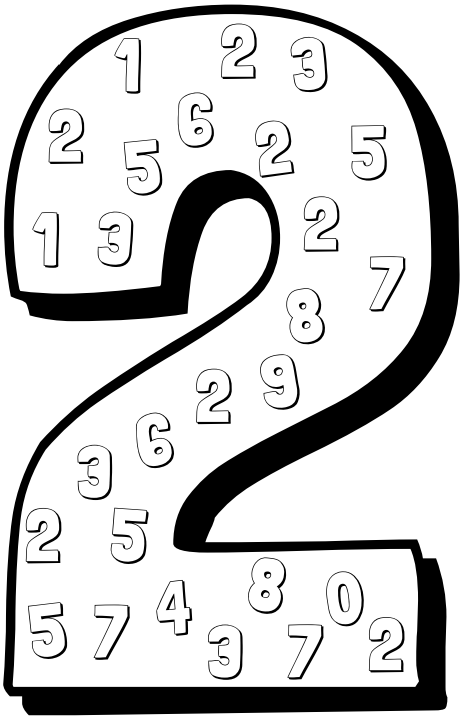

2 Sayısının içerisindeki 2 rakamlarını bulup daire içine alalım. Sayıları tamamlayalım.

2

2

2

annenin okulu

ÇİZGİ ÇALIŞMASI

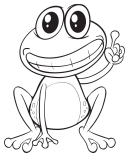

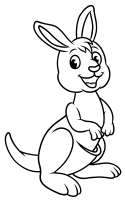

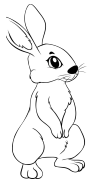

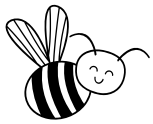

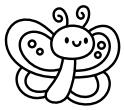

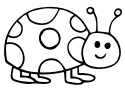

Aşağıdaki çizgi çalışmalarını tamamlar mısın?

annenin okulu