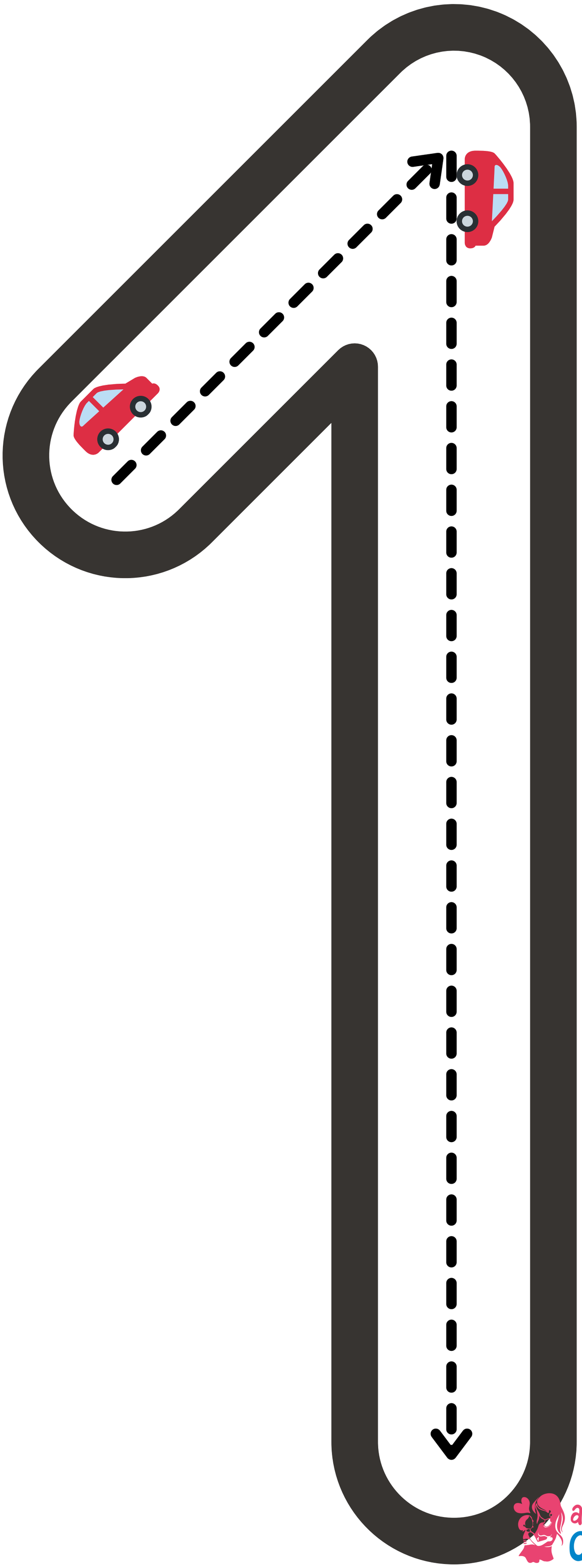

1 Rakamının içindeki arabaları ok işareti yönünde gidecekleri yere götürür müsün?

annenin okulu

1

Aşağıdaki 1 rakamlarından ters yazılanları bulup boyar mısın?

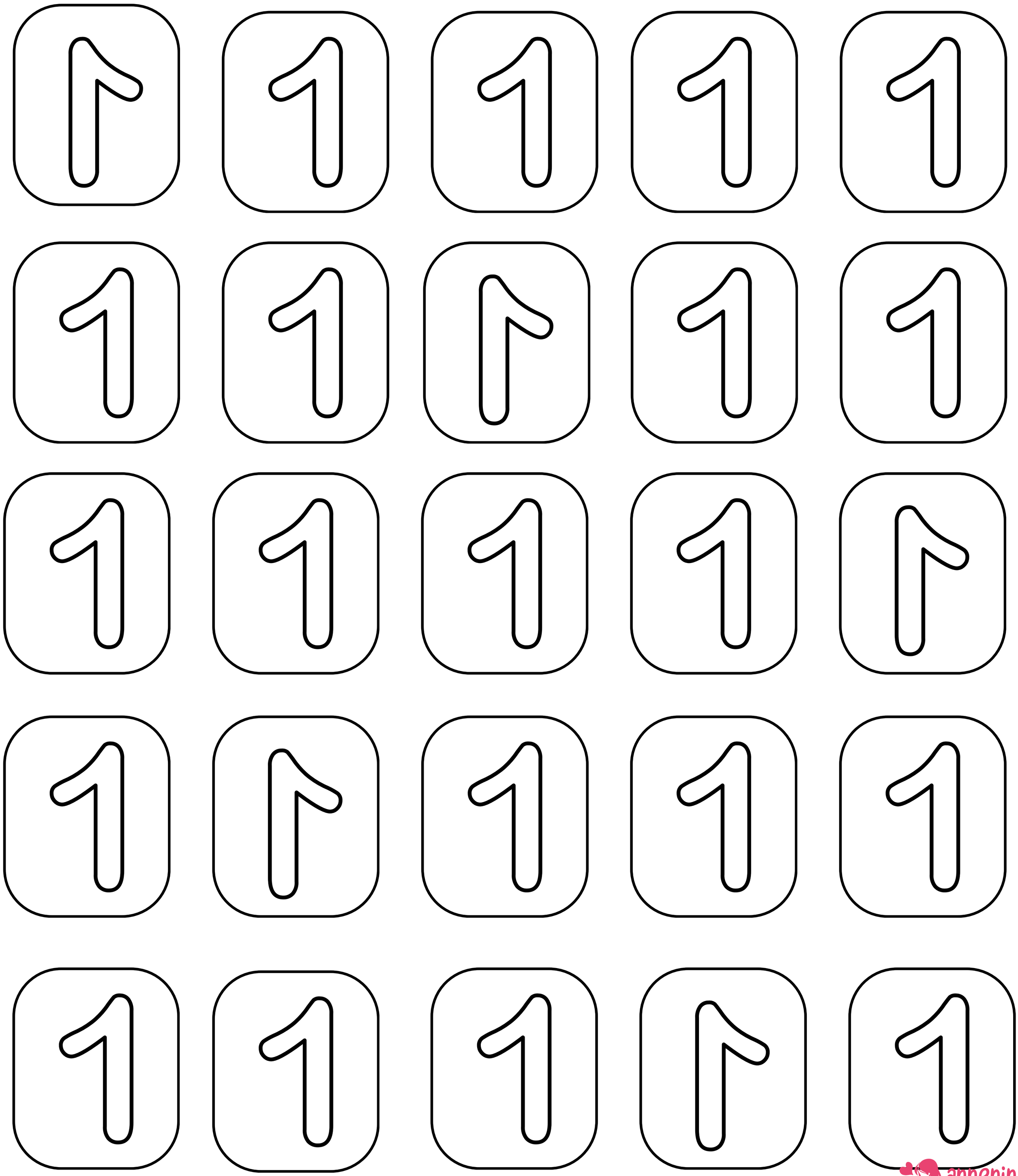

annenin okulu

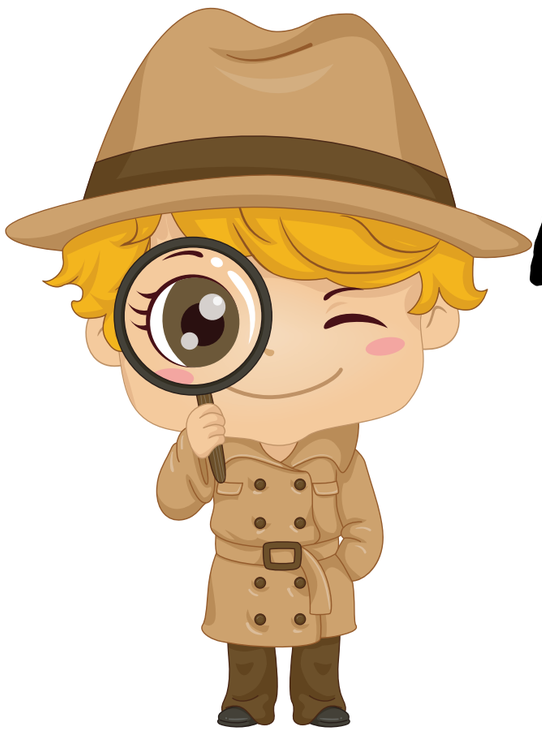

Aşağıdakilerden 1 yazan daireleri boyar mısın?

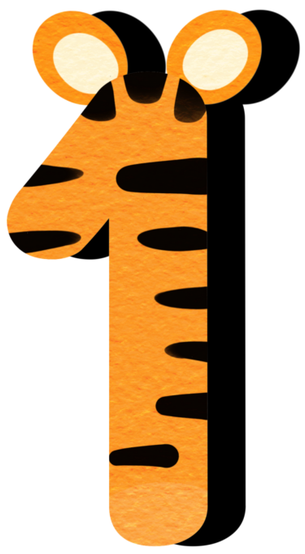

1 2 1 3 1

2 1 4 1 6

1 3 1 5 1

1 1 2 1 4

1 5 1 3 1

annenin okulu

1 Rakamını kullanarak resim çizer misin?

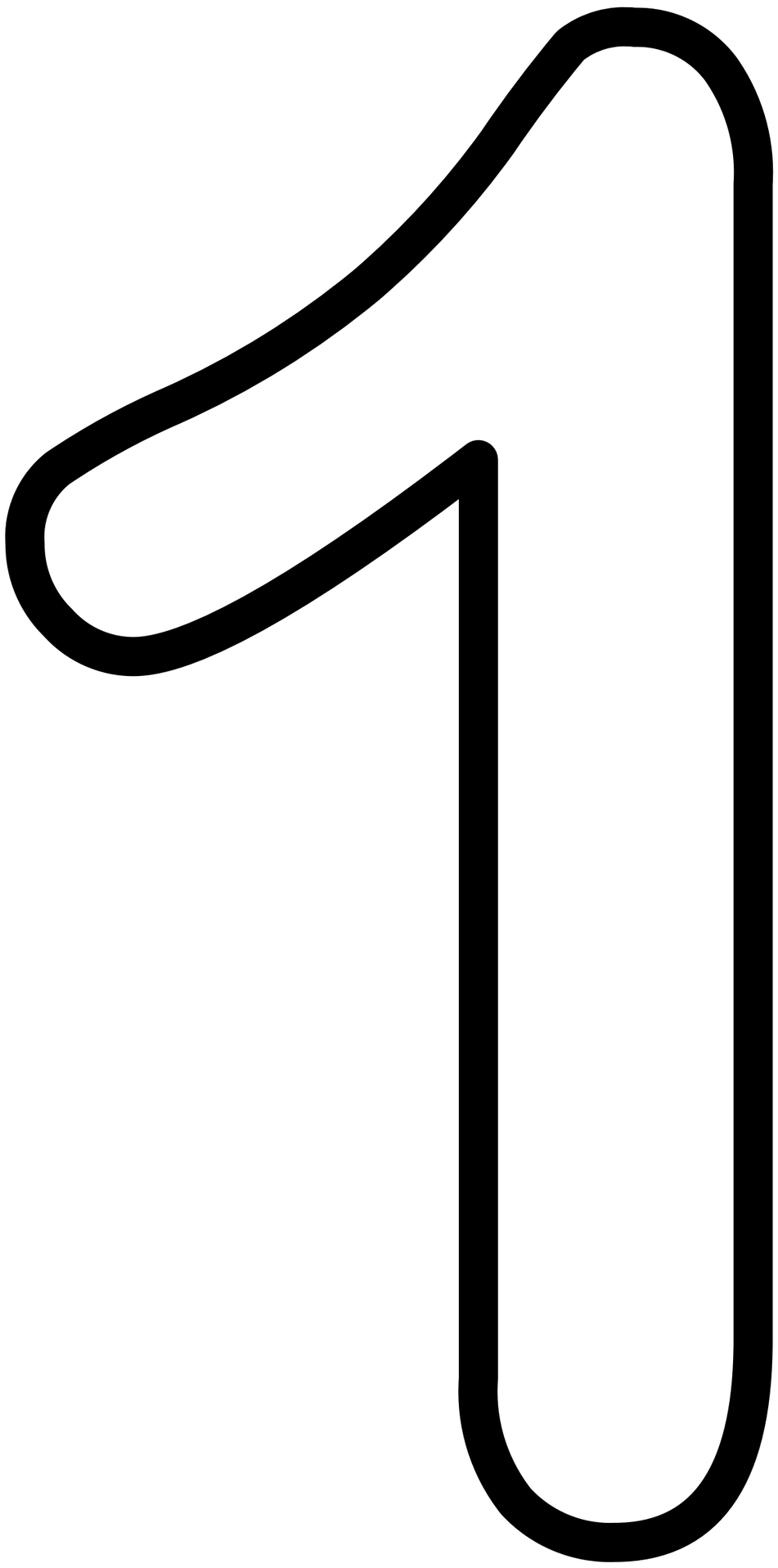

annenin okulu

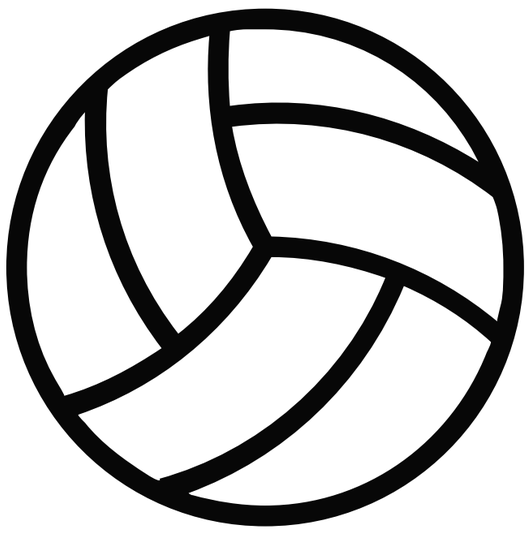

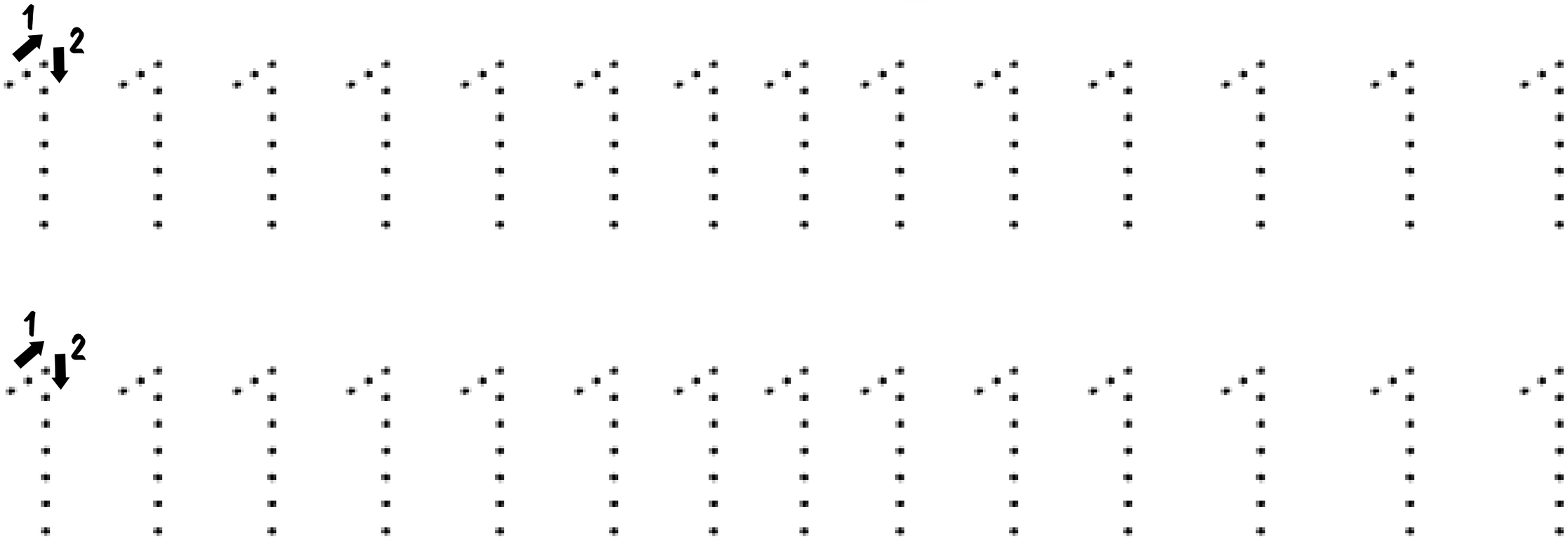

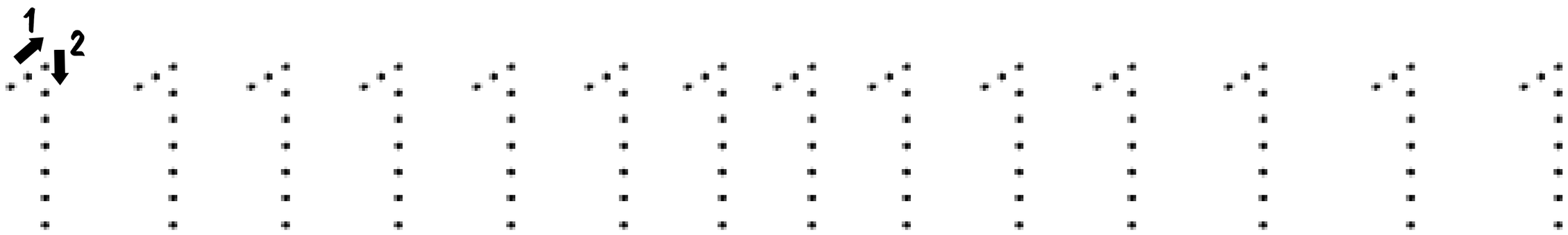

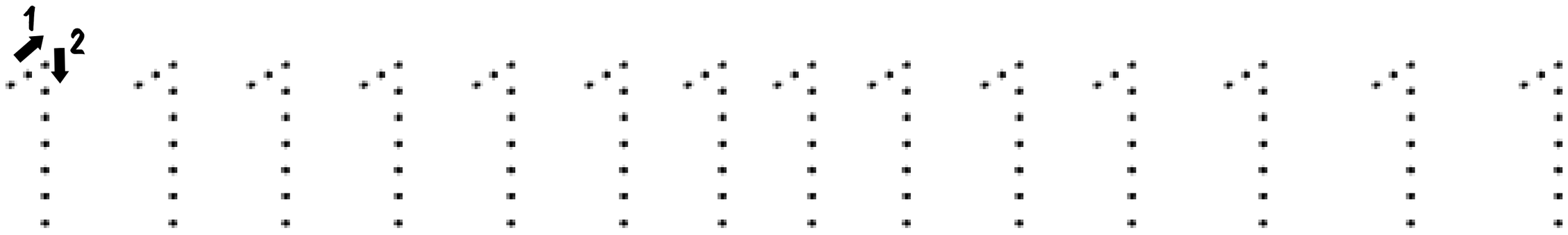

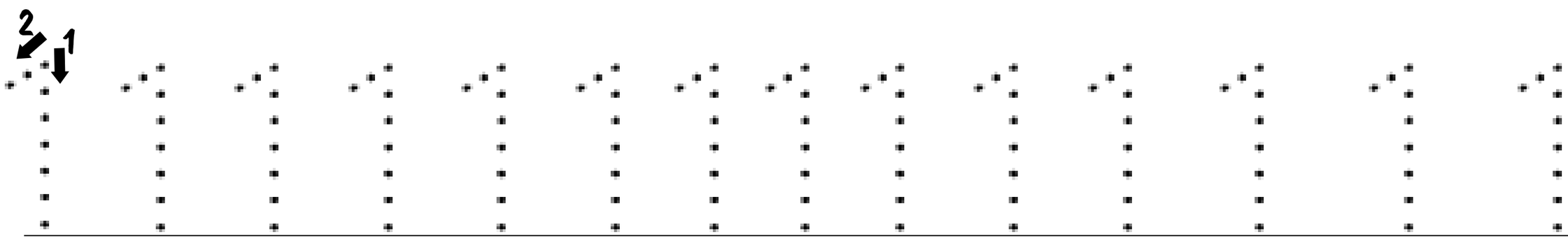

Aşağıda kaç tane top var?

Topu boyayıp 1 rakamını çizgilerinden giderek tamamlar mısın?

annenin okulu

Aşağıdaki resimleri inceleyip 1 tane olanları 1 Rakamına çizerek götürür müsün?

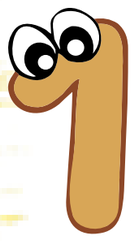

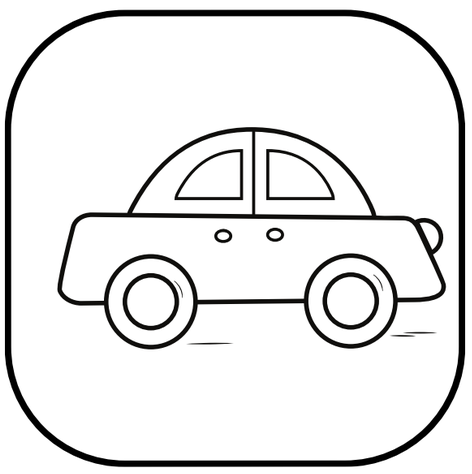

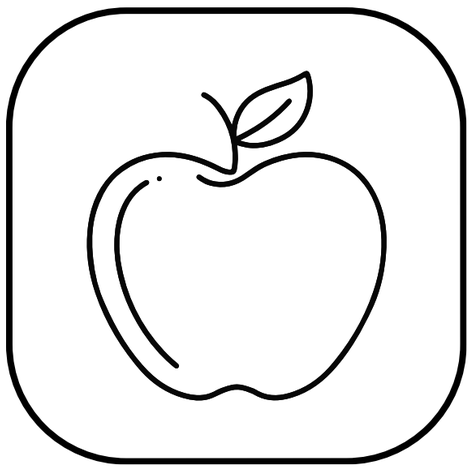

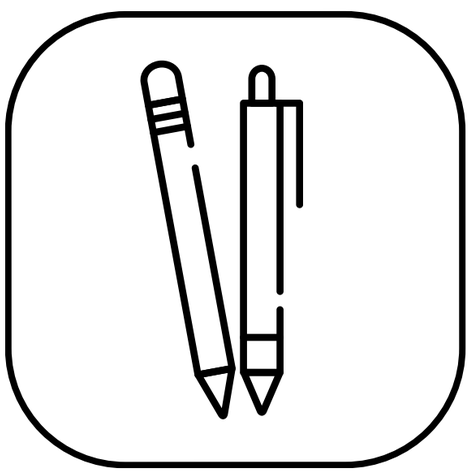

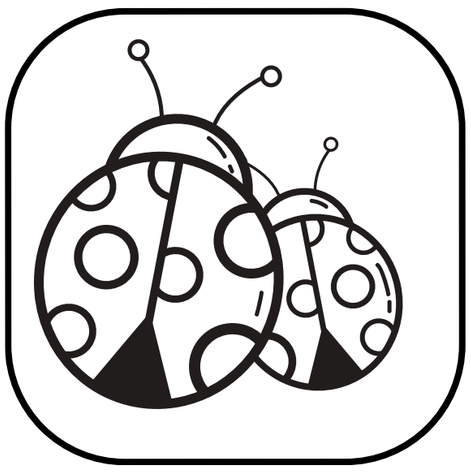

1

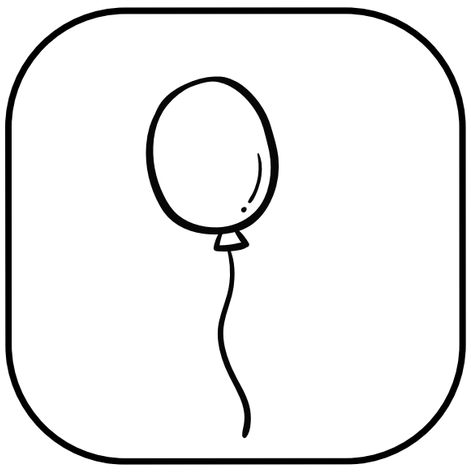

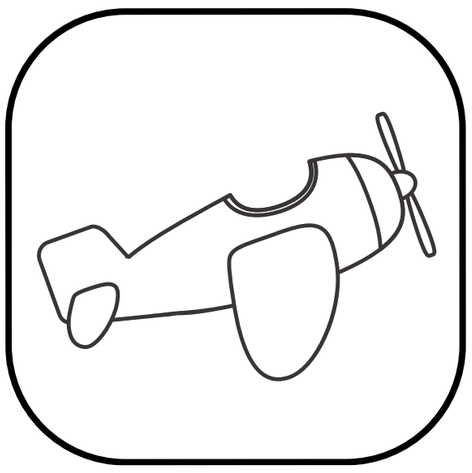

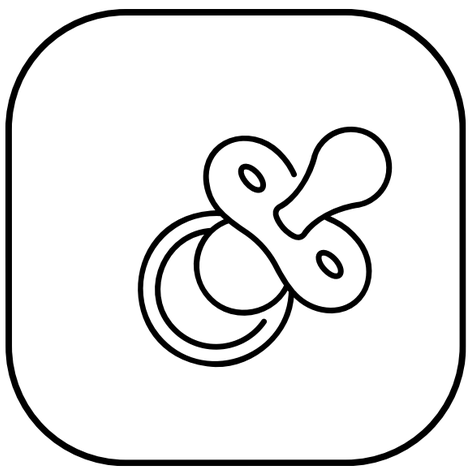

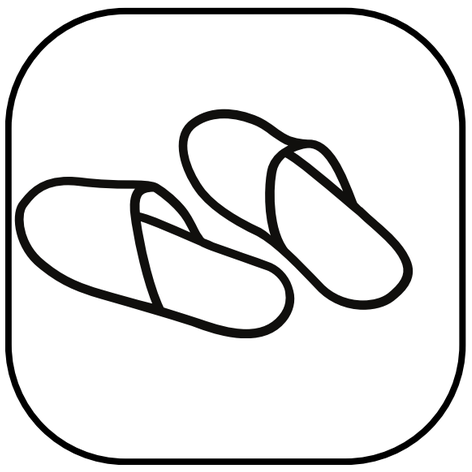

www.krokotak.com

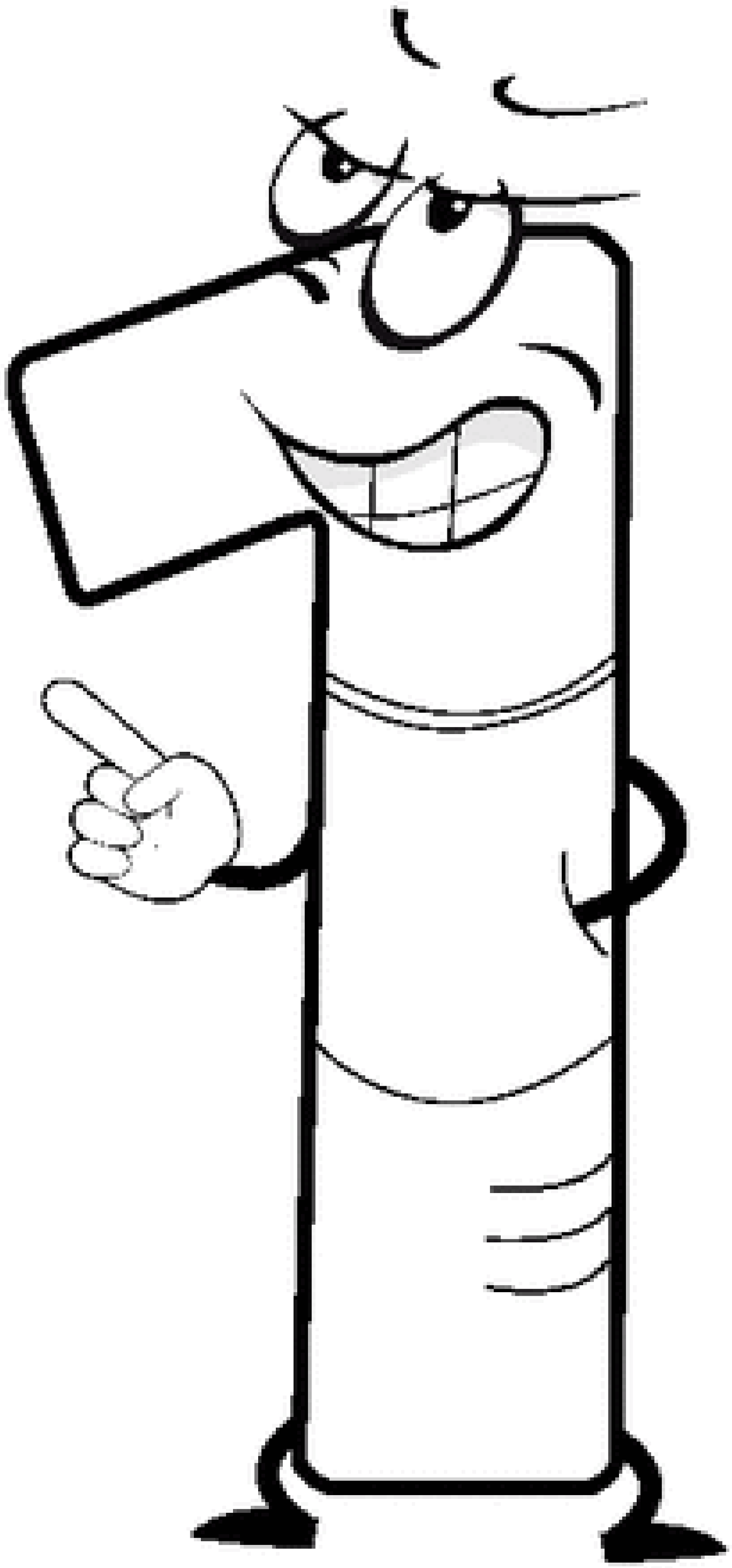

1 2 3 4 5 6 7 8 9

www.krokotak.com

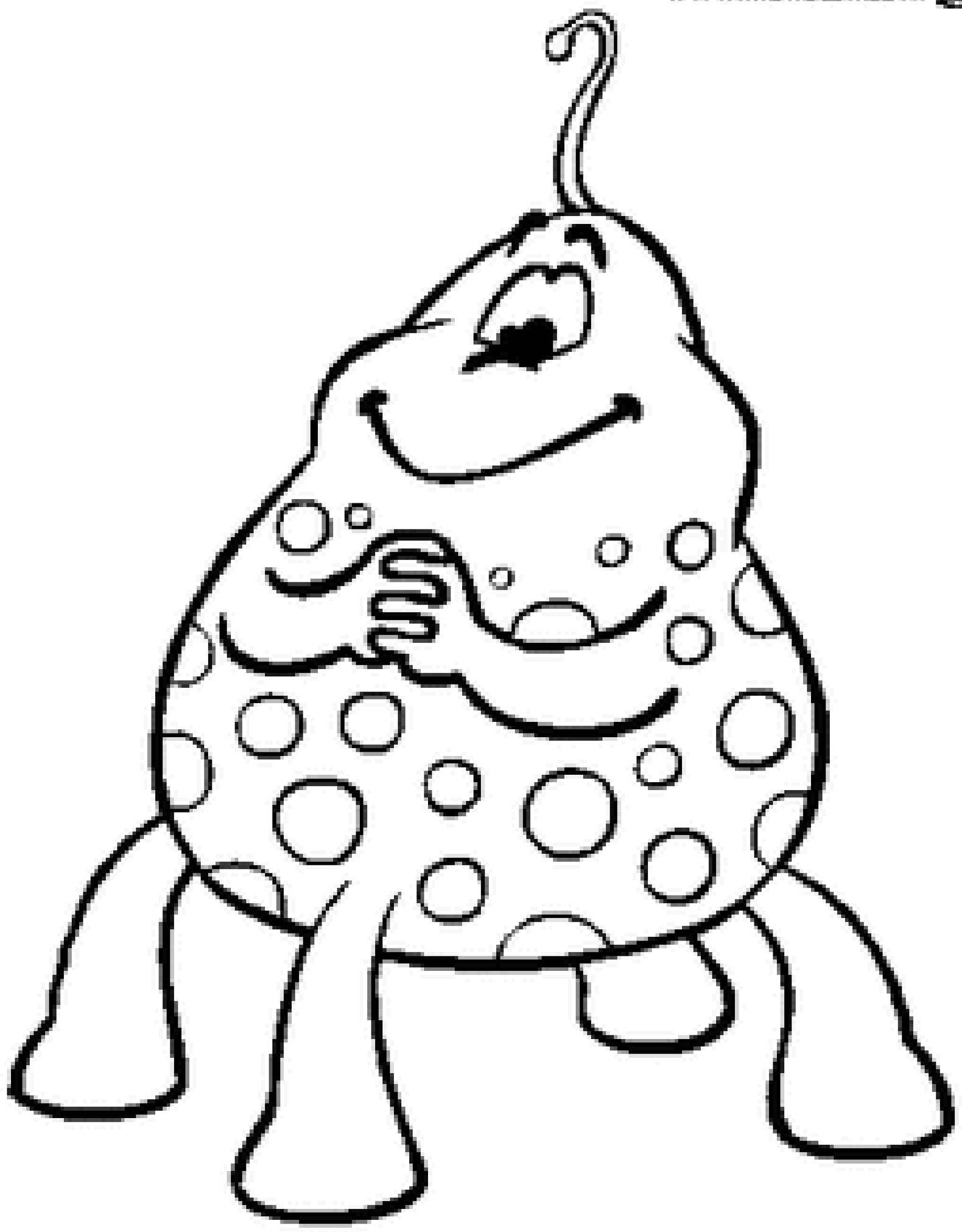

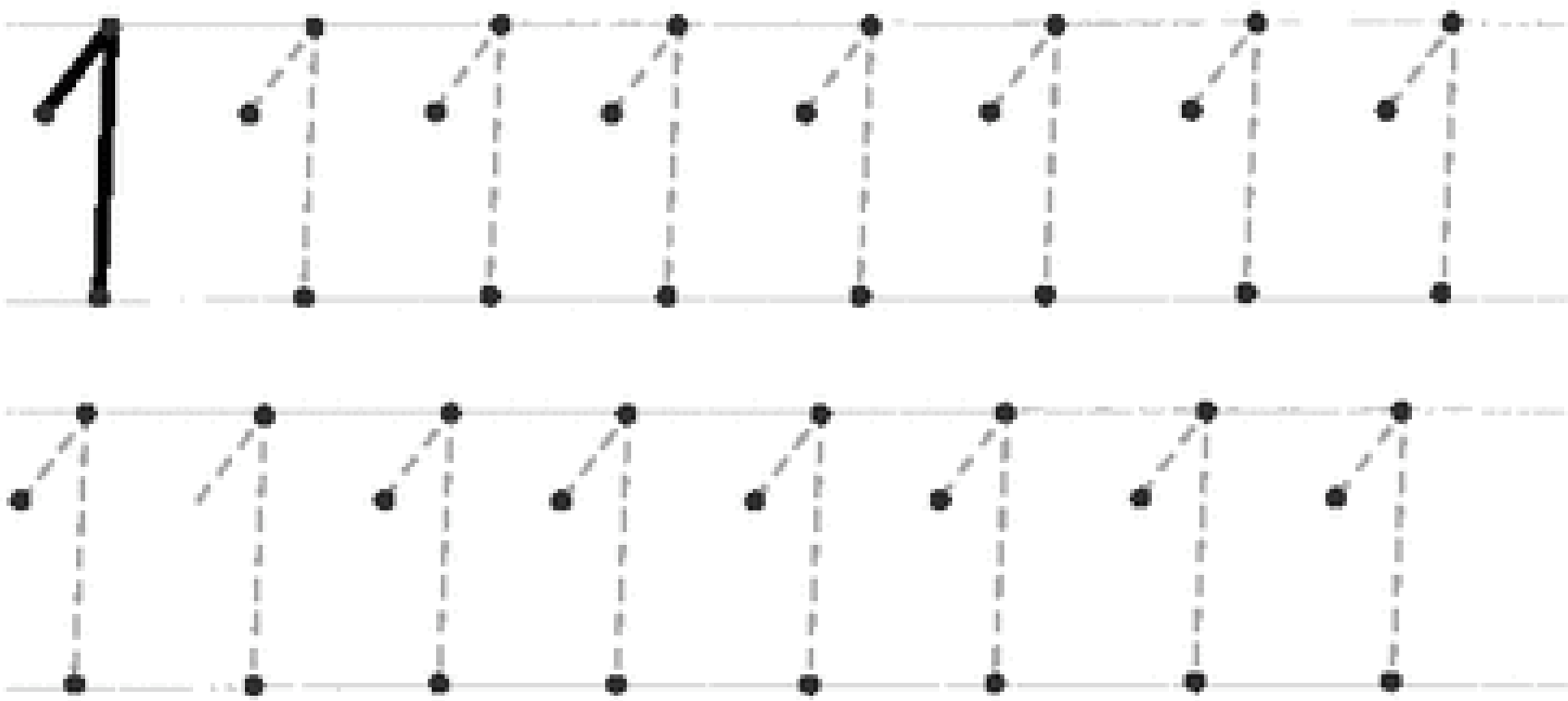

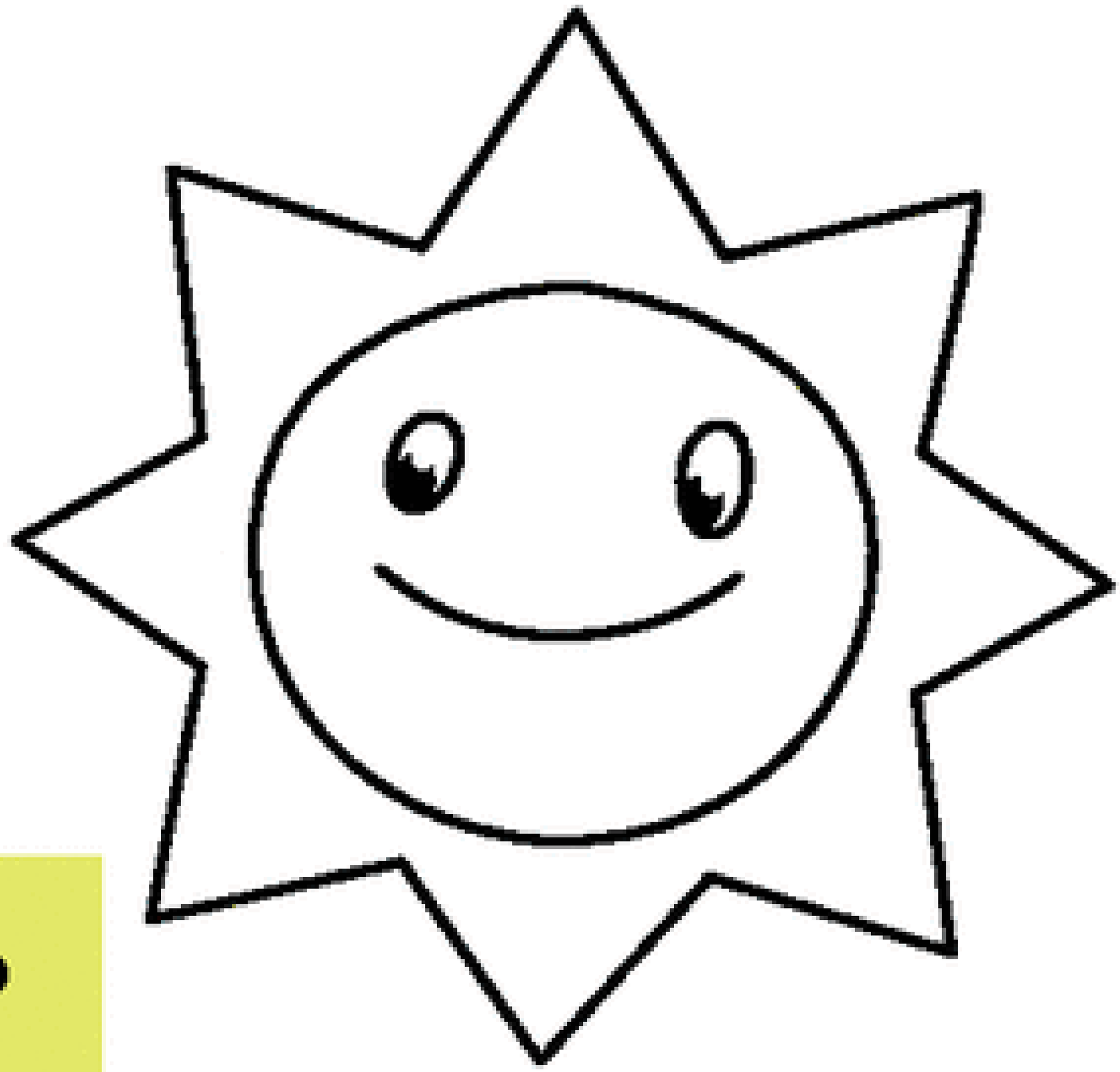

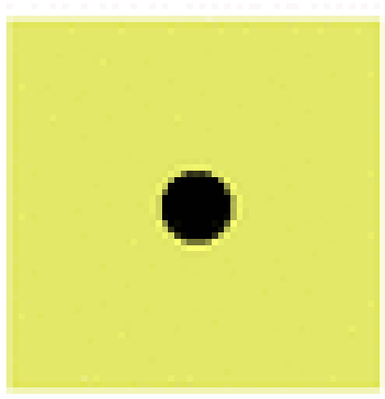

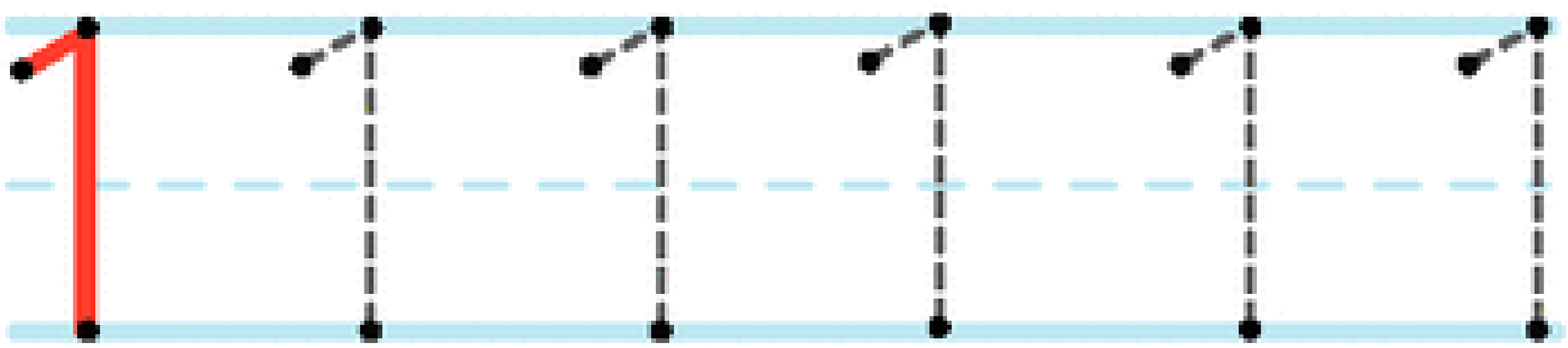